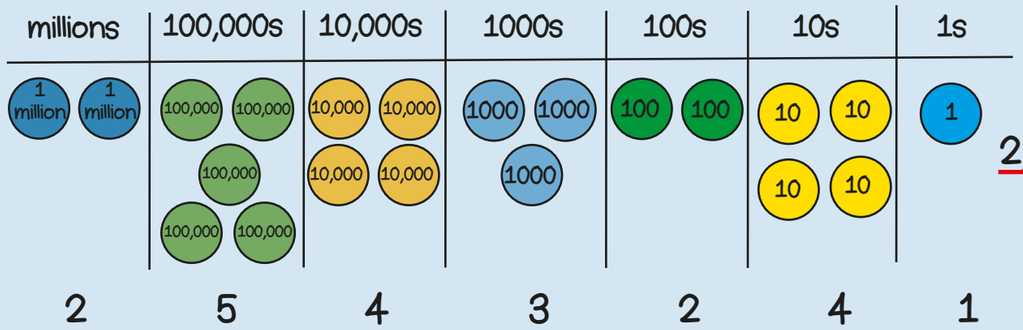

In order from smallest to largest

2,043,241 2,764,406 2,870,540

Stop and look.
What do you notice?

two million, five hundred and forty-three thousand, two hundred and forty-one

2 millions, 5 hundred thousands, 4 ten thousands, 3 thousands, 2 hundreds, 4 tens and 1 one

$-2 + 3 = 1$

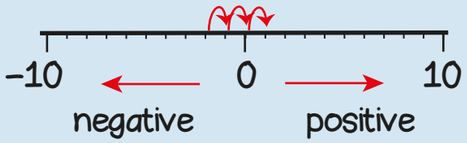

5 or more - round up
4 or less - round down

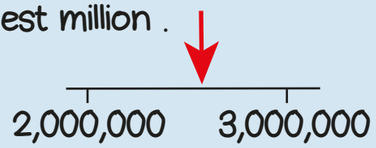

Round to the nearest million .

2,643,278 → 3,000,000

Multiplying and dividing by 10, 100 and 1000

M	HTh	TTh	Th	100s	10s	1s	$\frac{1}{10}$	$\frac{1}{100}$	$\frac{1}{1000}$	
					1	3	6			13.6 x 10 move digits one place left
				1	3	6				
		1	3	6	0	0				13.6 x 1000 move digits 3 places left
					1	3	6			13.6 ÷ 10 move digits one place right
					0	1	3	6		13.6 ÷ 100 move digits 2 places right

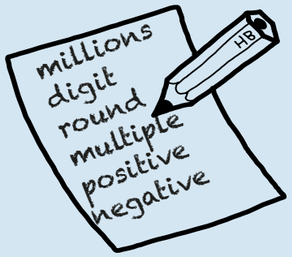

Ten times greater

Ten times smaller

1	2	3	4	5	6	7	8	9	10
11	12	13	14	15	16	17	18	19	20
21	22	23	24	25	26	27	28	29	30
31	32	33	34	35	36	37	38	39	40
41	42	43	44	45	46	47	48	49	50
51	52	53	54	55	56	57	58	59	60
61	62	63	64	65	66	67	68	69	70
71	72	73	74	75	76	77	78	79	80
81	82	83	84	85	86	87	88	89	90
91	92	93	94	95	96	97	98	99	100

A prime number has exactly 2 factors:
2, 3, 5, 7, 11, 13, 17, 19...

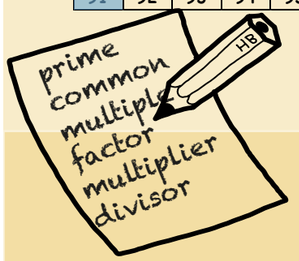

15 and 21 have the common factors 1 and 3

15 and 21 are common multiples of 3

If I know...
then I also know...
because...

$0.8 \times 7 = 8 \times 7 \div 10$

$4.2 \times 5 = 42 \div 2$

$56{,}000 \div 80 = 700$

```
   2427
x    38
  19416
  72810
  92226
```

```
      0139r3
24 | 3339
```

```
      0139.125
24 | 3339.000
```

1	24
2	48
4	96
5	120
8	192
10	240

$3339 \div 24 = 139 \text{ r}3 = 139\frac{3}{24}$

$= 139.13$ (to 2dp)

Year 6 Term 1

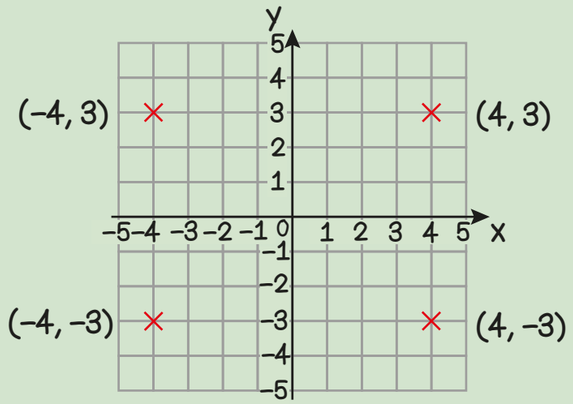

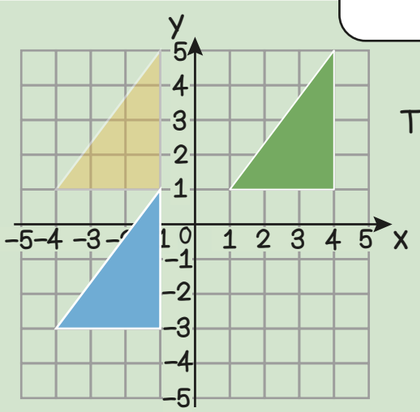

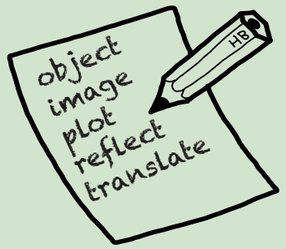

Translate the triangle
5 squares left and
4 squares down.

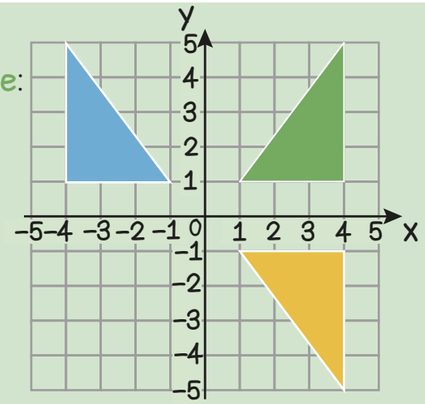

Reflect the triangle:
in the x axis
in the y axis

Licensed to and for the exclusive use for School organisation_Long Sutton Primary School

Simplify $\frac{7}{14}$

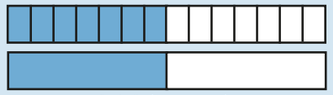

7 and 14 have the common factor 7

$\frac{7}{14} \xrightarrow{\div 7} \frac{1}{2}$

Compare

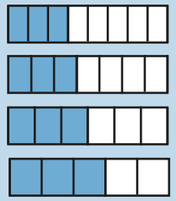

$\frac{3}{8} < \frac{3}{7}$

$\frac{3}{7} < \frac{3}{6}$

$\frac{3}{6} < \frac{3}{5}$

The larger the denominator the smaller the equal parts.

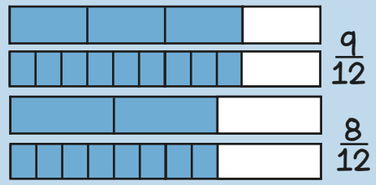

$\frac{3}{4}$ and $\frac{2}{3}$ have the common denominator 12

so $\frac{3}{4} > \frac{2}{3}$ because $\frac{9}{12} > \frac{8}{12}$

Order

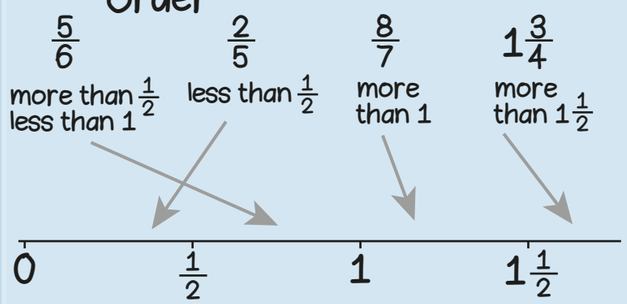

Order of Operations

$6 - 2 + 4 = 8$	Only addition and subtraction - complete the calculation from left to right
$6 \div 2 \times 4 = 12$	Only multiplication and division - complete the calculation from left to right
$6 + 4 \times 2 = 14$	Complete multiplication before addition or subtraction
$(6 + 4) \times 2 = 20$	Complete the calculations in brackets first
$6^2 + 4 \div 2 = 20$	Calculate indices before other operations

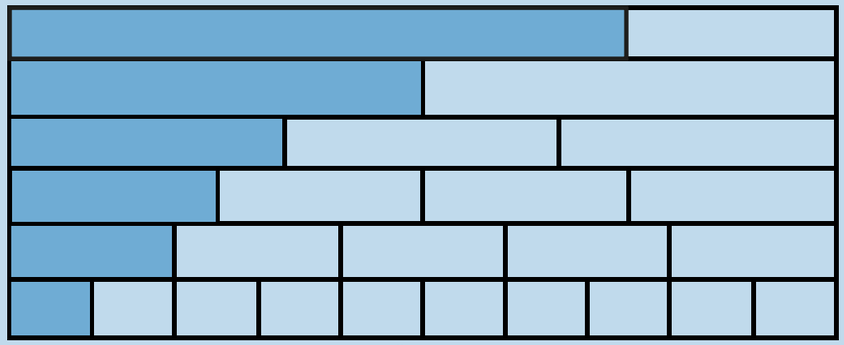

If I know... then I also know... because...

$0.75 = \frac{3}{4}$ 75%

$0.5 = \frac{1}{2}$ 50%

$0.33... = \frac{1}{3}$ 33.33...%

$0.25 = \frac{1}{4}$ 25%

$0.2 = \frac{1}{5}$ 20%

$0.1 = \frac{1}{10}$ 10%

So $0.3 = 30\% = \frac{3}{10}$

$\frac{1}{5} = 0.2$ so

$\frac{2}{5} = 0.125$

$\frac{1}{4} = 0.25 = \frac{2}{8}$ so

$\frac{1}{8} = 0.125$

simplify
equivalent
proper
improper
percent

Year 6 Term 2

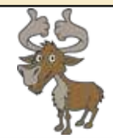

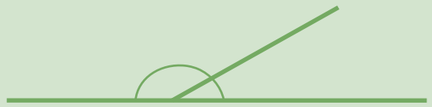

The sum of the angles at a point on a straight line is 180°

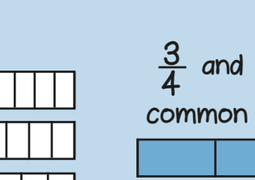

The sum of the angles at a point is 360°

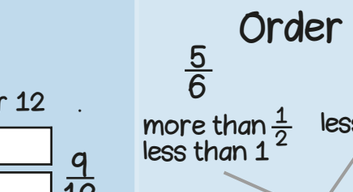

Vertically opposite angles are equal

vertically
opposite
radius
diameter
circumference

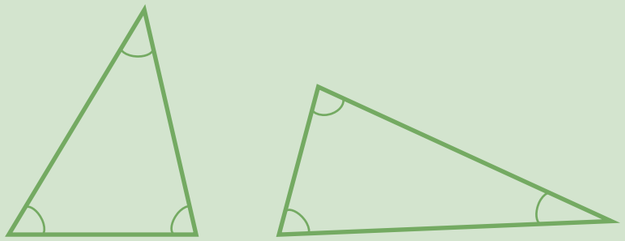

The sum of the angles in a triangle is 180°

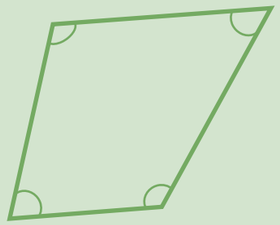

The sum of the angles in a quadrilateral is 360°

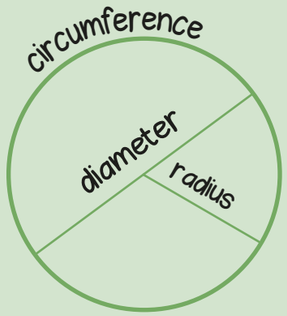

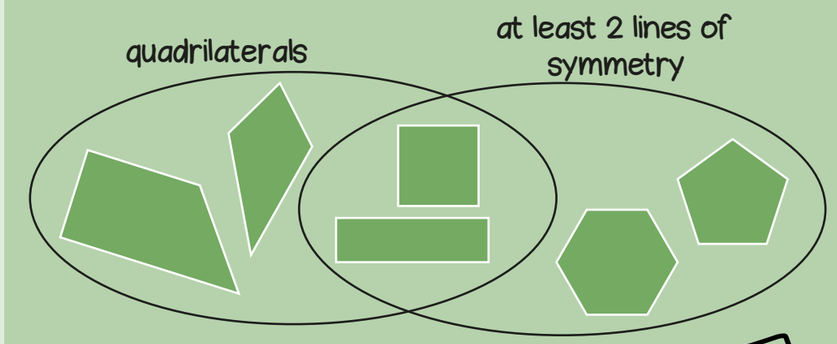

Parts of circle

	curved surface	no curved surface
prism		
not a prism		

properties
symmetry
parallel
prism
pyramid

Licensed to and for the exclusive use for School organisation_Long Sutton Primary School

Year 6 Term 3

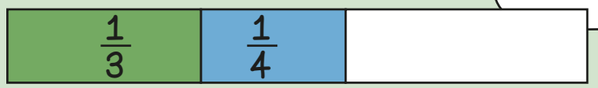

$\frac{1}{3} + \frac{1}{4}$

I can't describe the sum!.

$\frac{1}{3} = \frac{4}{12}$ $\frac{1}{4} = \frac{3}{12}$

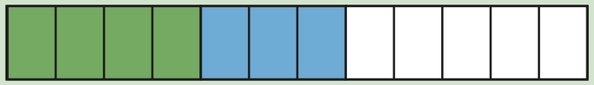

Find a common denominator.

$\frac{4}{12} + \frac{3}{12} = \frac{7}{12}$

I can add fractions with the same denominator.

so

$\frac{1}{3} + \frac{1}{4} = \frac{7}{12}$

Adding mixed numbers. $2\frac{5}{8} + 1\frac{1}{4}$

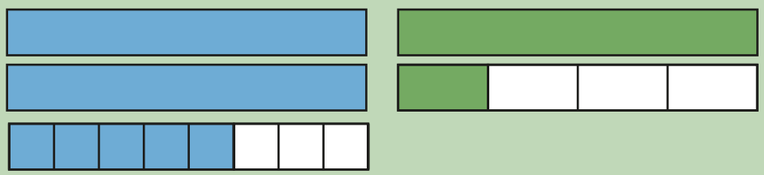

Add the whole numbers.

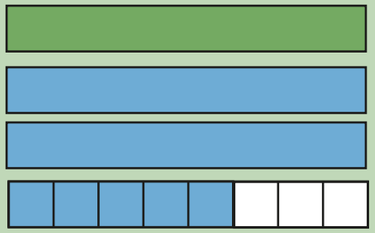

Add the fractions by finding a common denominator.

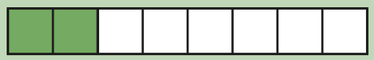

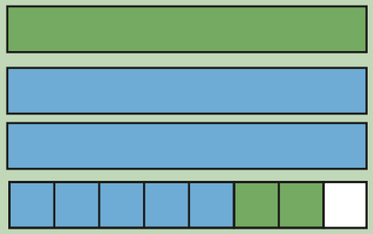

$\frac{1}{4} = \frac{2}{8}$

$= 3\frac{5}{8} + \frac{2}{8}$ $= 3\frac{7}{8}$

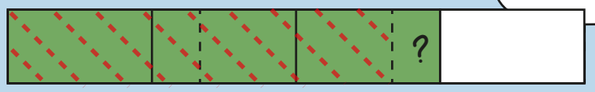

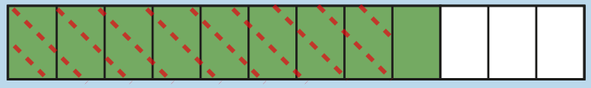

$\frac{3}{4} - \frac{2}{3}$

I can't describe the part that is left!.

$\frac{3}{4} = \frac{9}{12}$ $\frac{2}{3} = \frac{8}{12}$

Find a common denominator.

$\frac{9}{12} - \frac{8}{12} = \frac{1}{12}$

I can subtract fractions with the same denominator.

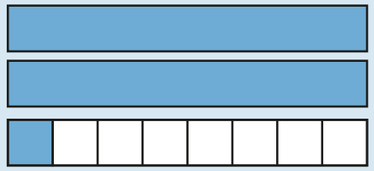

Subtracting mixed numbers.

$2\frac{1}{8} - 1\frac{1}{4}$

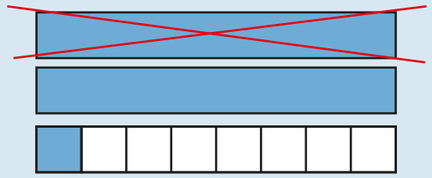

Subtract the whole numbers.

$= 1\frac{1}{8} - \frac{1}{4}$

Subtract the fraction by finding a common denominator.

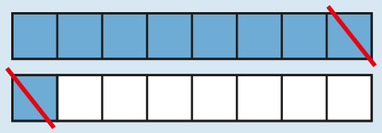

$\frac{1}{4} = \frac{2}{8}$

$= 1\frac{1}{8} - \frac{2}{8}$

$= \frac{7}{8}$

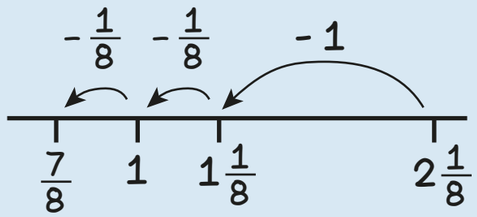

Or on a number line.

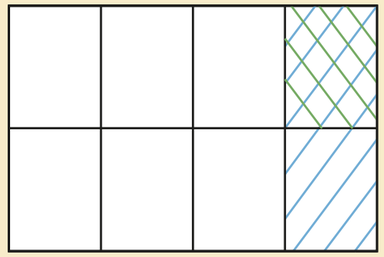

$\frac{1}{2}$ of $\frac{1}{4} = \frac{1}{8}$

$\frac{1}{2} \times \frac{1}{4} = \frac{1}{8}$ $\frac{1}{4} \div 2 = \frac{1}{8}$

$\frac{1}{3}$ of $\frac{2}{5} = \frac{2}{15}$

$\frac{1}{3} \times \frac{2}{5} = \frac{2}{15}$ $\frac{2}{5} \div 3 = \frac{2}{15}$

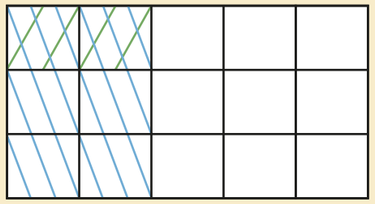

$\frac{3}{5} \div 3 = \frac{1}{5}$

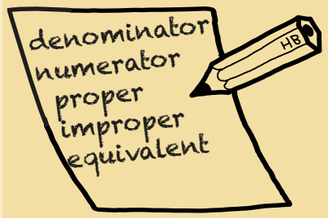

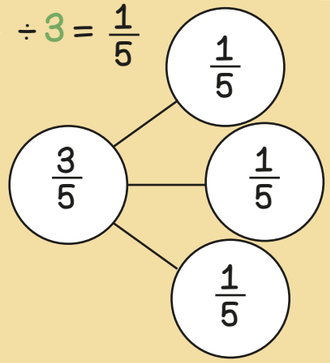

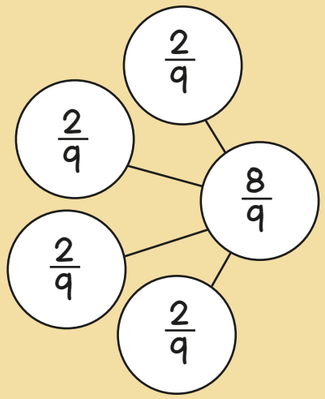

$\frac{8}{9} \div 4 = \frac{2}{9}$

www.buzzardpublishing.com

Licensed to and for the exclusive use for School organisation_Long Sutton Primary School

www.candomathsclub.co.uk

Year 6 Term 4

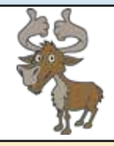

M	HTh	TTh	Th	100s	10s	1s	$\frac{1}{10}$	$\frac{1}{100}$	$\frac{1}{1000}$
					1	3	6		
				1	3	6			
		1	3	6	0	0			
						1	3	6	
						0	1	3	6

Ten times greater

Ten times smaller

Converting units by multiplying and dividing by 10, 100 and 1000

13.6 x 10
move digits 1 place left

13.6 x 1000
move digits 3 places left

13.6 ÷ 10
move digits 1 place right

13.6 ÷ 100
move digits 2 places right

1m = 100 cm
13.6 x 100 = 1360
so 13.6m = 1360cm

1km = 1000 m
13.6 x 1000 = 13600
so 13.6km = 13,600m

1l = 1000 ml
13600 ÷ 1000 = 13.6
so 13,600ml = 13.6litres

1cm = 10 mm
13.6 x 10 = 136
so 13.6cm = 136mm

When converting from a larger unit to a smaller unit, multiply because there will be more of them.

1kg = 1000 g
1360 ÷ 1000 = 1.36
so 1360g = 1.36kg

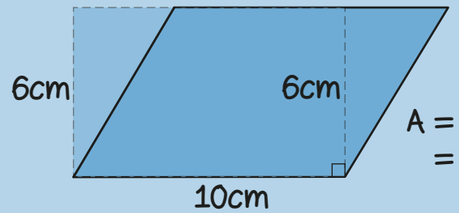

Area of a parallelogram
= base x perpendicular height

A = 10 x 6
= 60cm^2

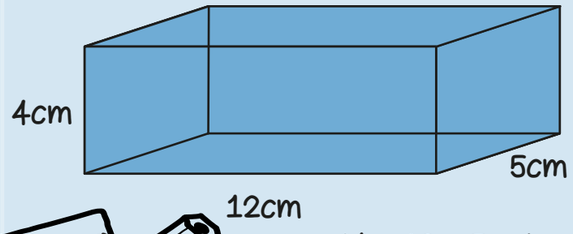

Volume of a cuboid = length x width x height

V = 12 x 5 x 4
= 12 x 20
= 240cm^3

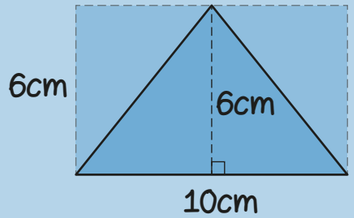

Area of a triangle
= $\frac{1}{2}$ x base x perpendicular height

A = $\frac{1}{2}$ x 10 x 6
= 30cm^2

A = 10 x 6 ÷ 2
= 30cm^2

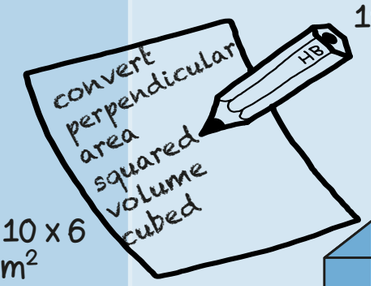

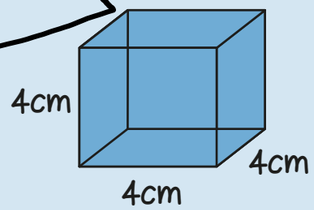

V = 4 x 4 x 4
= 16 x 4
= 64cm^3

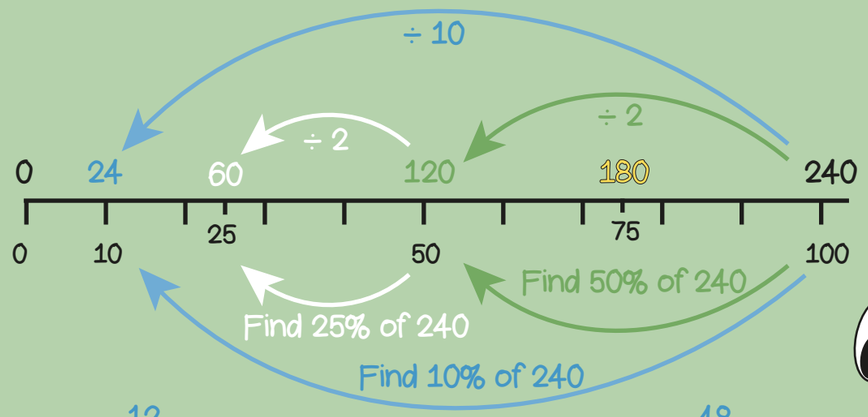

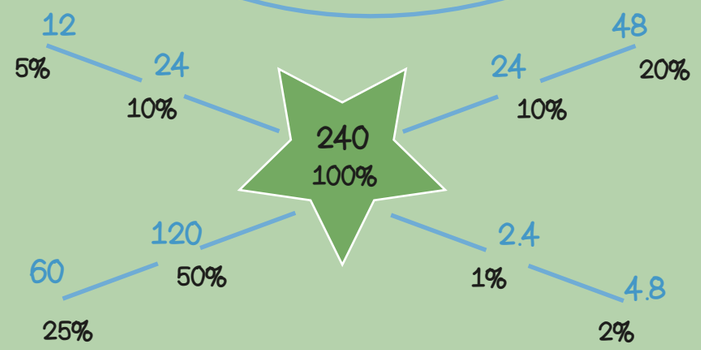

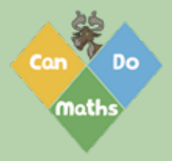

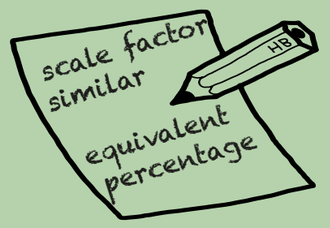

3 green for every 2 yellow

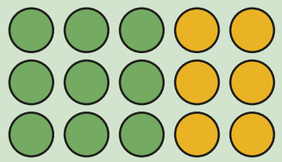

green	yellow	total
3	2	5
6	4	10
9	6	15

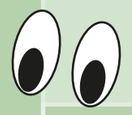

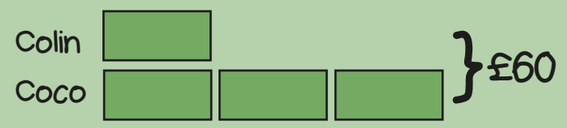

Colin and Coco share £60
Coco gets 3 x more than Colin.

so 1 part = 60 ÷ 4 = 15
So Colin gets £15
and Coco gets £15 x 3 = £45

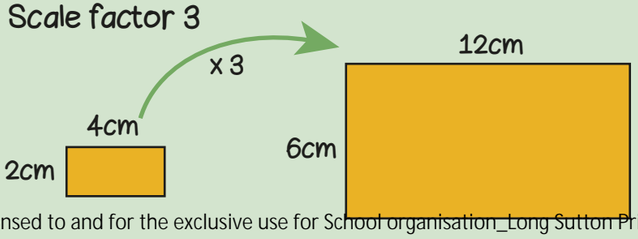

Scale factor 3

$a + a = 2a$
$a \times a = a^2$

If $a = 3$
$2a = 2 \times 3 = 6$
$a^2 = 3 \times 3 = 9$

Buying a mug costs £8 for the mug plus £4 per colour. How much would it cost to get a mug with 3 colours?
£8 + 4 x 3 = £20

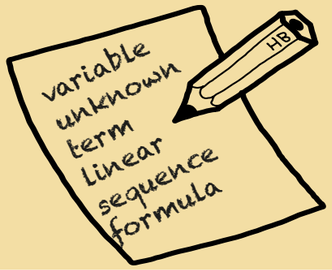

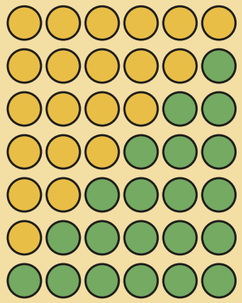

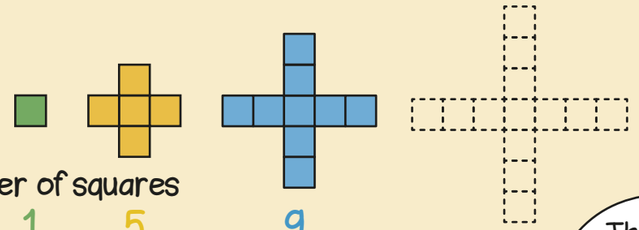

$a + b = 6$

If $a = 0$ then $b = 6$

$a = 1$	$b = 5$
$a = 2$	$b = 4$
$a = 3$	$b = 3$
$a = 4$	$b = 2$
$a = 5$	$b = 1$
$a = 6$	$b = 0$

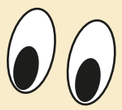

Number of squares
1 5 9 ...
+4 +4 +4

The next term in the linear sequence is
9 + 4 = 13

www.buzzardpublishing.com

Licensed to and for the exclusive use for School organisation_Long Sutton Primary School

www.candomathsclub.co.uk